Wheels or No Wheels?

How many wheels can you see in each **picture** below? **Name** each **item** (use the attached **Hints List** if necessary).

1. 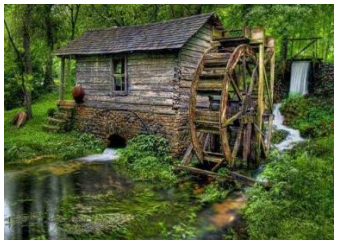

2. 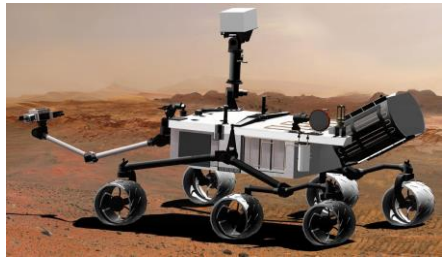

3. 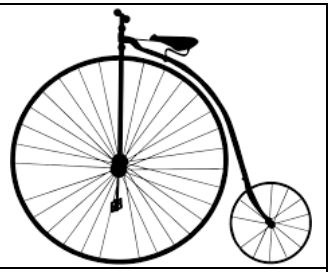

4. 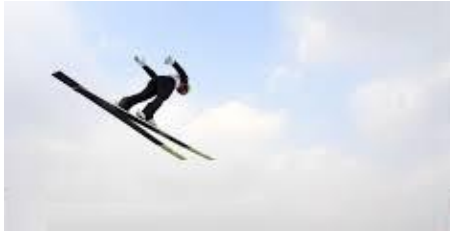

5. 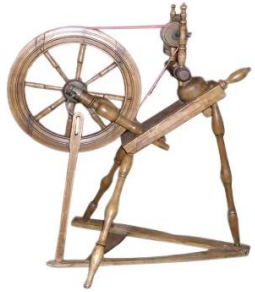

6. 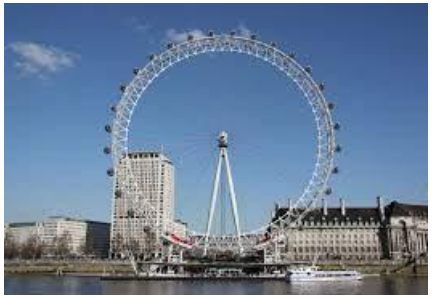

7. 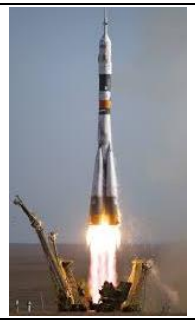

8. 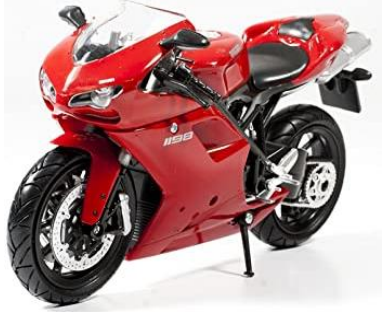

9. 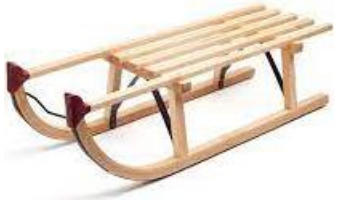

10. 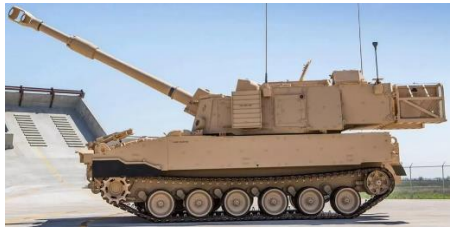

11. 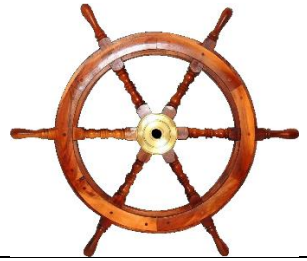

12. 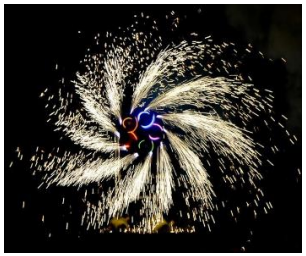